1.

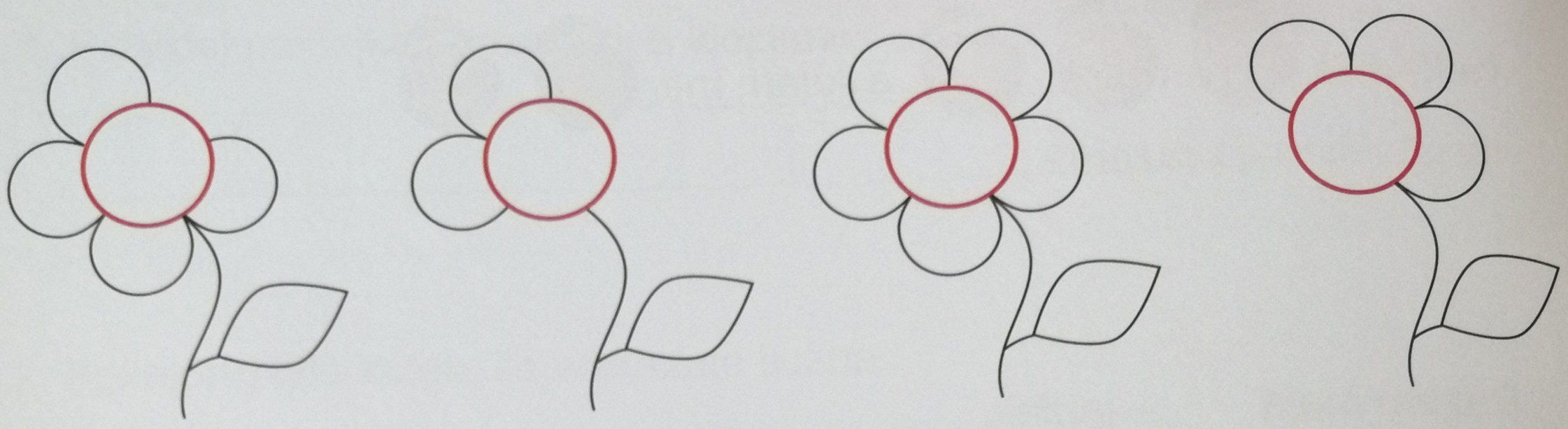

Napisz w środku każdego kwiatka liczbę jego płatków.

2. Oblicz.

1 + 3 = ☐

3 + 2 = ☐

2 + 2 = ☐

2 + 1 + 2 = ☐

2 + 2 + 1 = ☐

1 + 2 + 2 = ☐

5 - 3 = ☐

4 - 1 = ☐

5 - 2 = ☐

3.

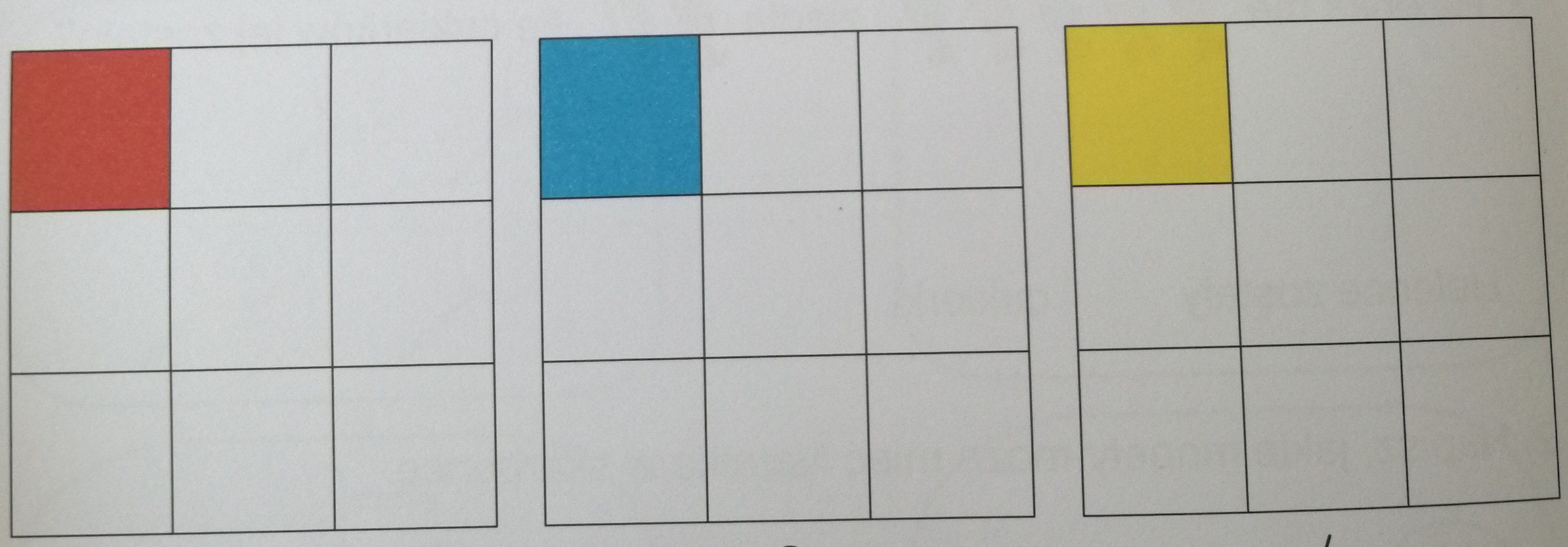

Dokończ kolorowanie okienek, aby było ich tyle, ile wskazuje podana liczba.

5 3 4

4.

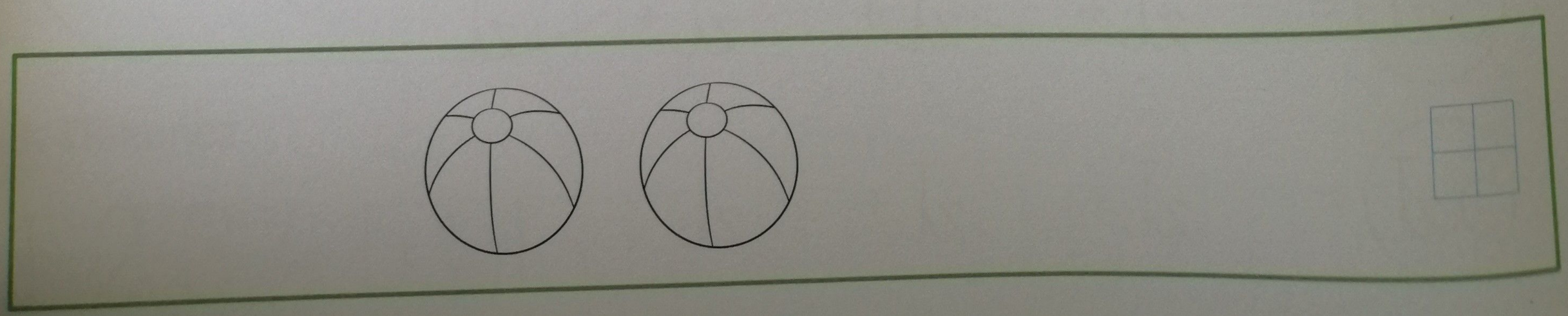

Po prawej stronie narysuj dwie piłki, a po lewej jedną. Ile ich jest? Napisz.